FISA DE LUCRU

DOMENIUL STIINTE- Matematica

1.

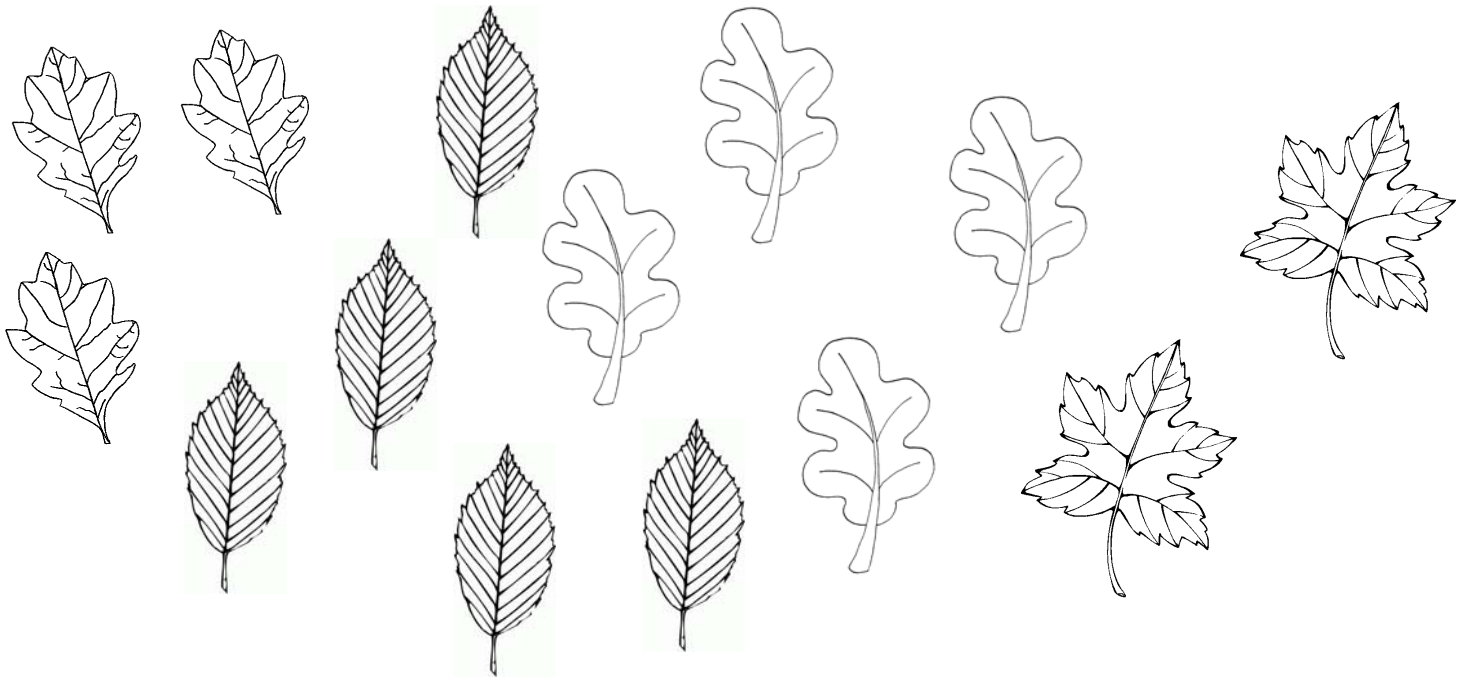

Formează (prin încercuire) mulțimi de frunze de același fel. Colorează mulțimea cu cele mai multe elemente.

2.

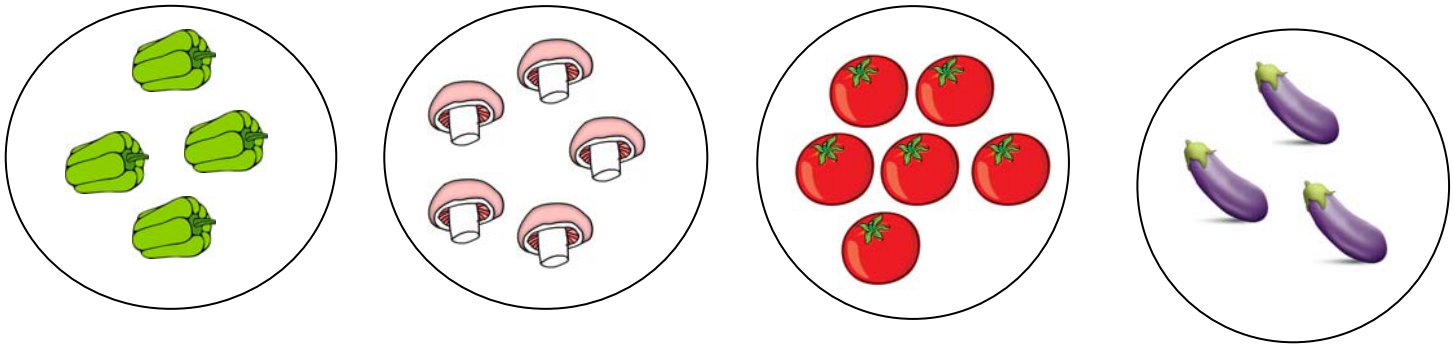

Unește fiecare mulțime de legume cu cifra corespunzătoare:

0 1 2 3 4 5 6 7 8 8